Grade 1

OLYMPIAD 2023 - 24 REASONING

Total Questions: 35 Total Marks: 35 Time: 1hr Set: A

Question: 1

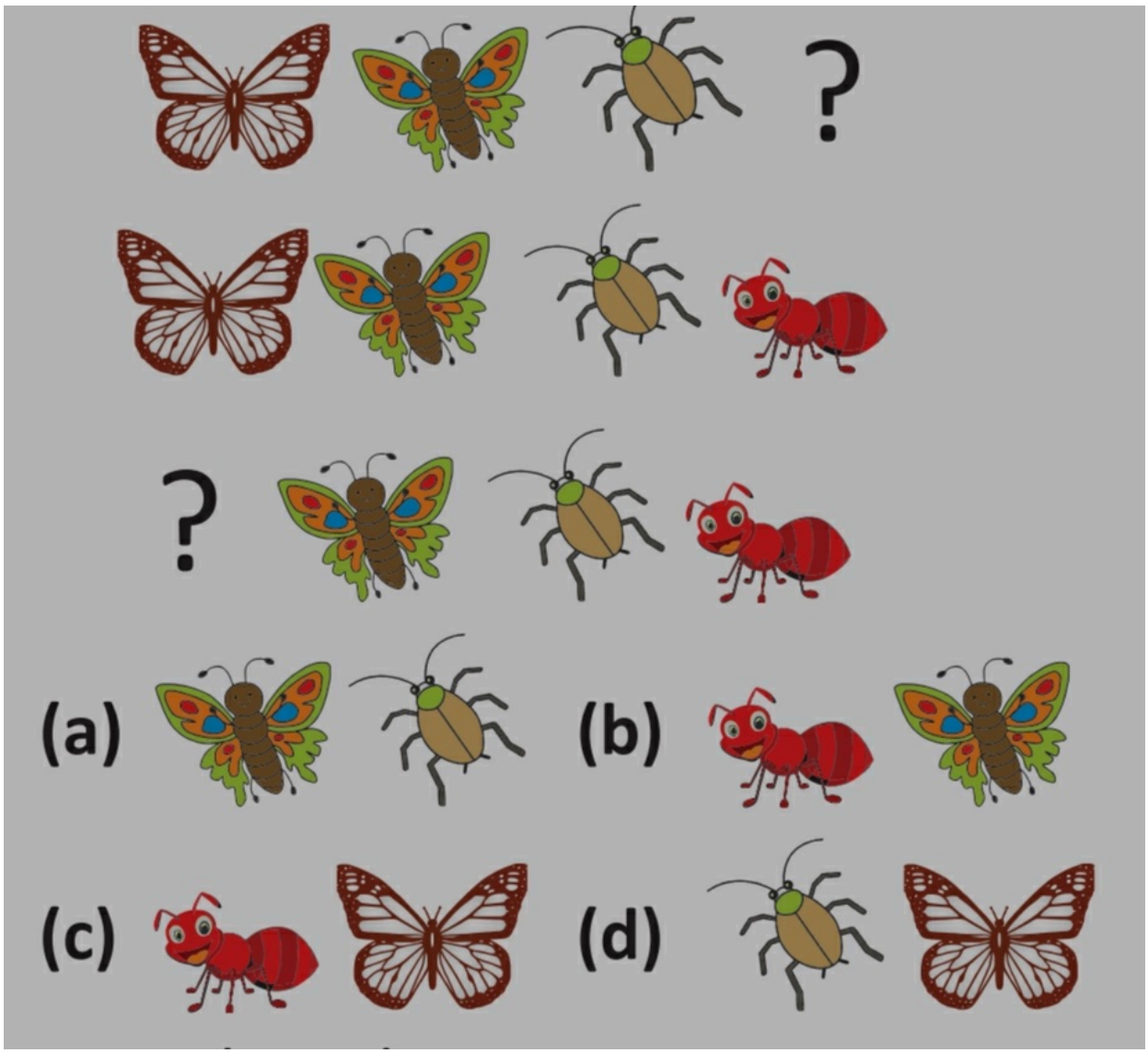

of 35 QID: 19944 Marks: 1

Complete the pattern

- A. a
- B. b
- C. c
- D. d

Print ID: 202442622341993

Question: 2

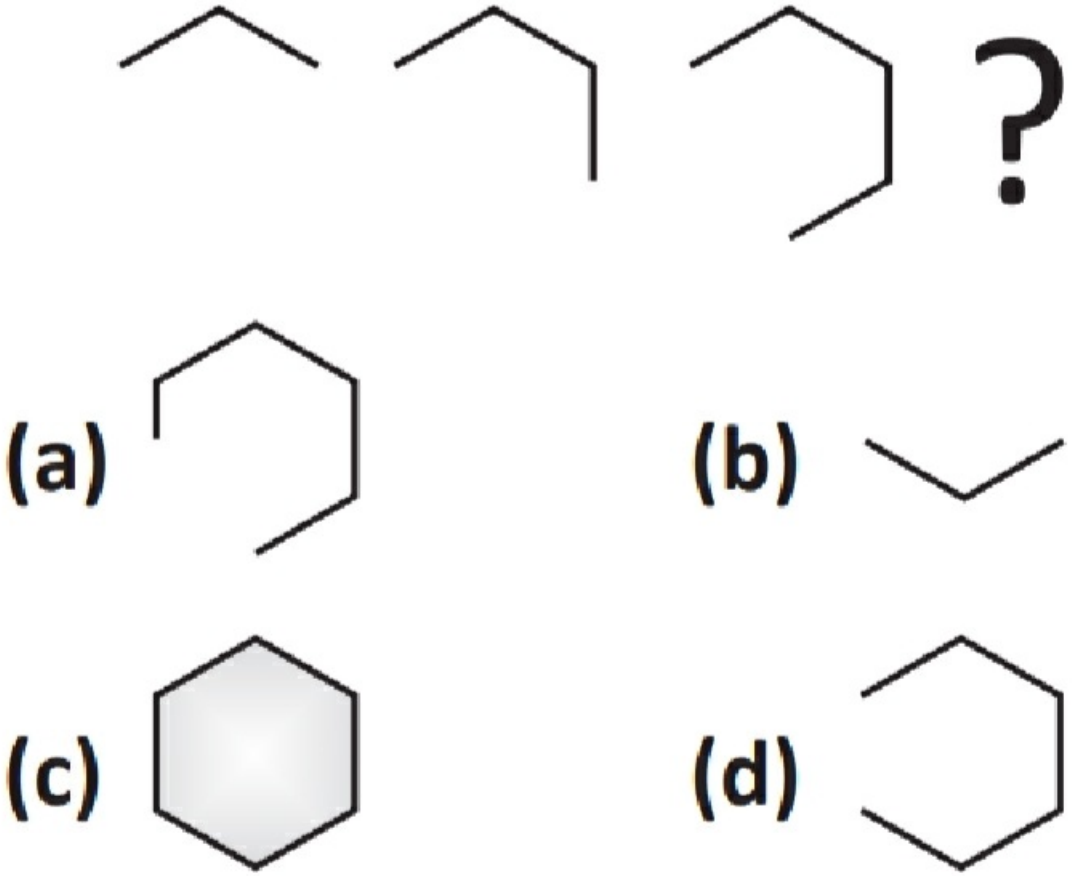

of 35 QID: 19945 Marks: 1

What should be the last figure ?

- **A.** a
- **B.** b
- **C.** c
- **D.** d

Question: 3

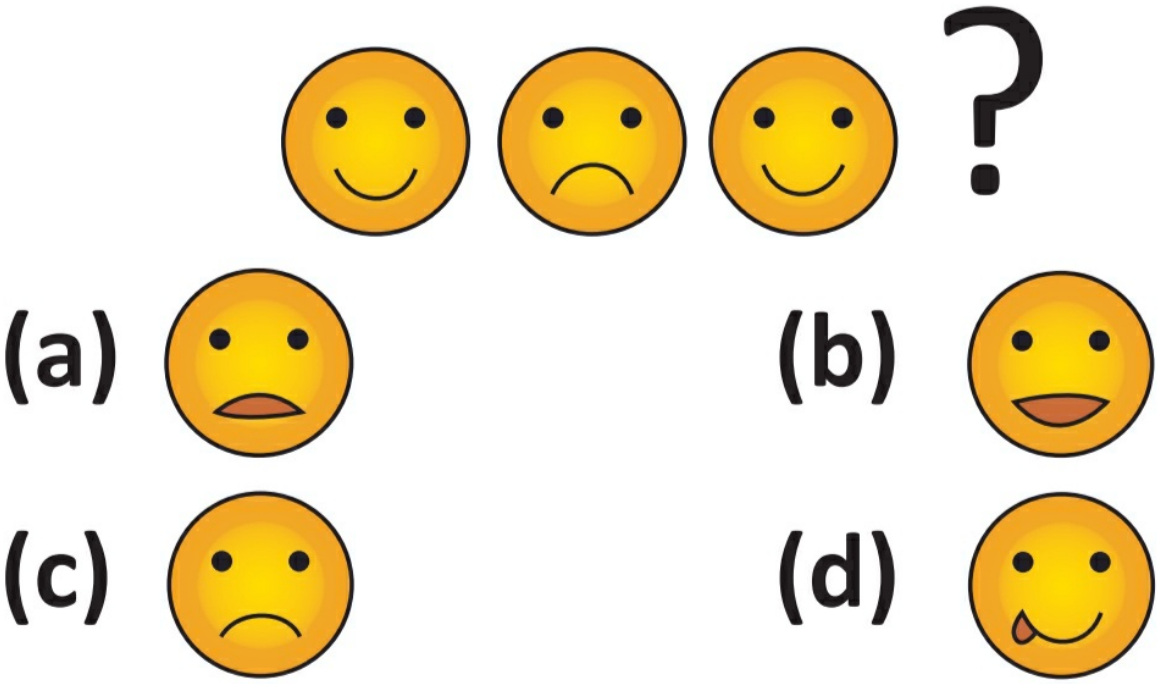

of 35 QID: 19946 Marks: 1

What should be the last face ?

- A. a
- B. b
- C. c
- D. d

Question: 4 of 35 QID: 19947 Marks: 1

Identify the missing term: 9,11,13,15,?

- A. 17
- B. 18
- C. 20
- D. 22

Question: 5

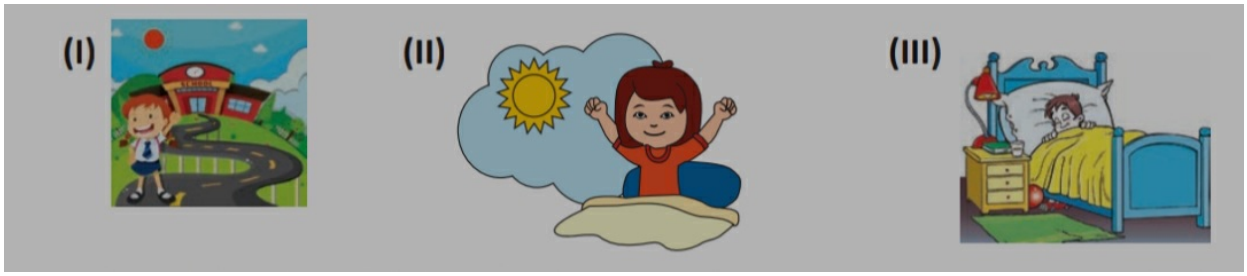

of 35 QID: 19948 Marks: 1

What is the opposite order in which these works are done in a day?

- A. ii,i,iii
- B. iii,i,ii
- C. iii,ii,i
- D. i,ii,iii

Question: 6 of 35 QID: 19949 Marks: 1

Ashley has to go to dentist on 5th Monday of July 20xx. On which date will Ashley go to the dentist?

July 20XX						
S	M	T	W	T	F	S
	1	2	3	4	5	6
7	8	9	10	11	12	13
14	15	16	17	18	19	20
21	22	23	24	25	26	27
28	29	30	31			

- **A.** 29th July
- **B.** 30th July
- **C.** 26th July
- **D.** 12th July

Question: 7 of 35 QID: 19950 Marks: 1

If today is Monday, then day after tomorrow will be ?

- **A.** Friday
- **B.** Tuesday
- **C.** Wednesday
- **D.** Thursday

Question: 8

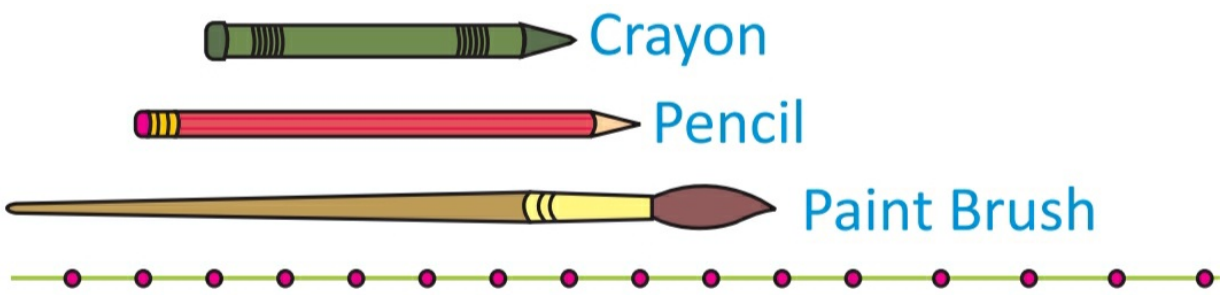

of 35 QID: 19951 Marks: 1

What is the shortest and longest thing from the give figures?

- **A.** Crayon, Paint Brush
- **B.** Pencil, Paint Brush
- **C.** Pencil , Crayon
- **D.** Paint Brush, Crayon

Question: 9

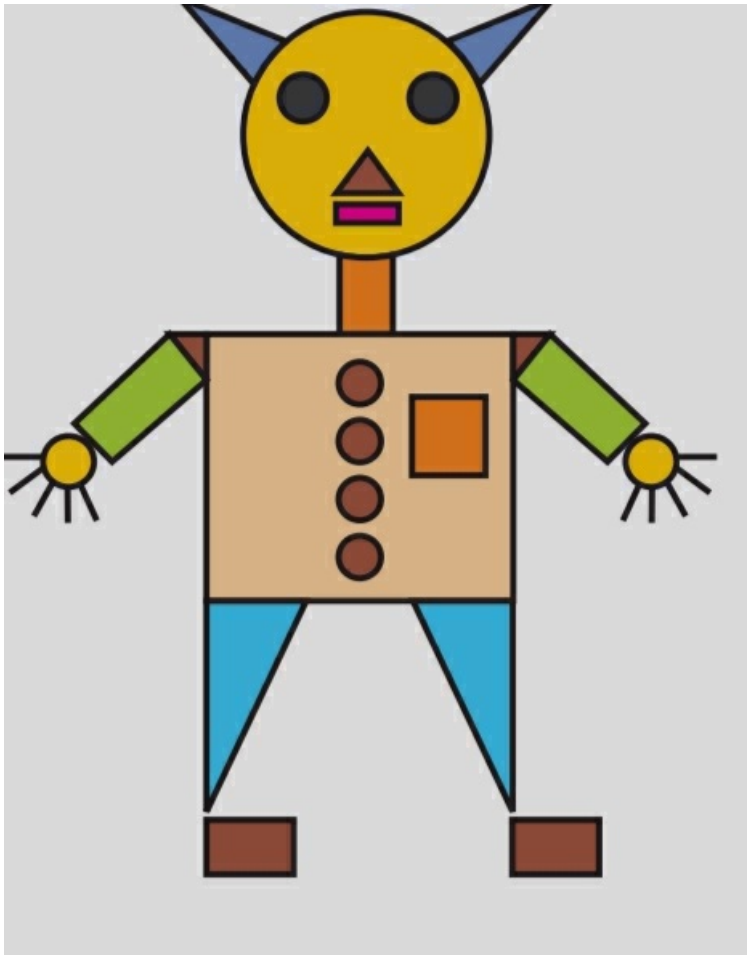

of 35 QID: 19952 Marks: 1

Count the number of circles in the given figure.

- **A.** 7
- **B.** 9
- **C.** 3
- **D.** 5

Question: 10

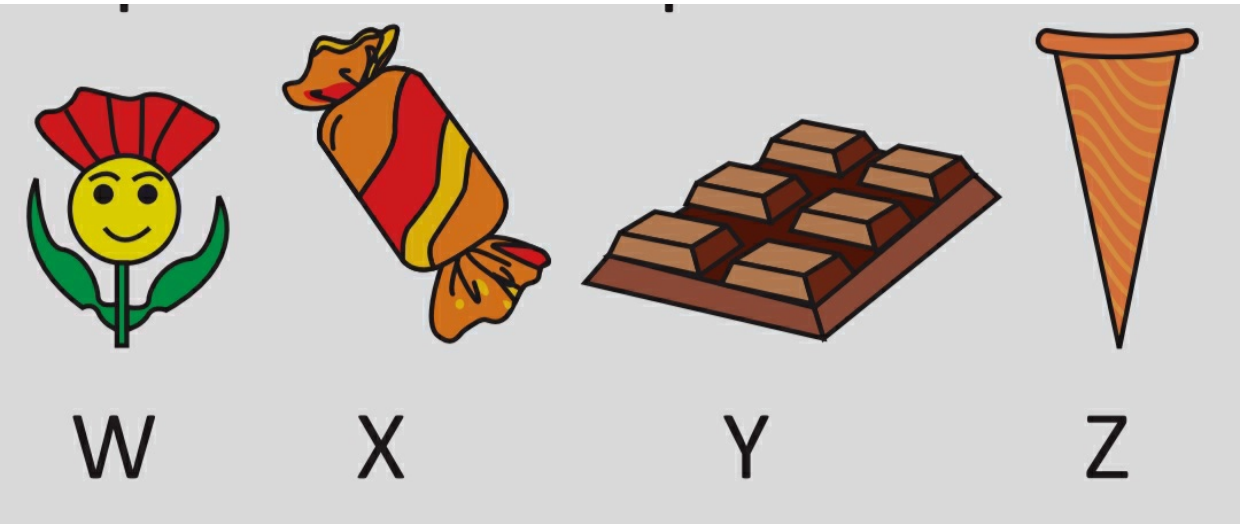

of 35 QID: 19953 Marks: 1

Riley sees the following pictures in a book. Help her to identify the cylindrical shape from the picture she saw .

- A. w
- B. y
- C. x
- D. z

Question: 11

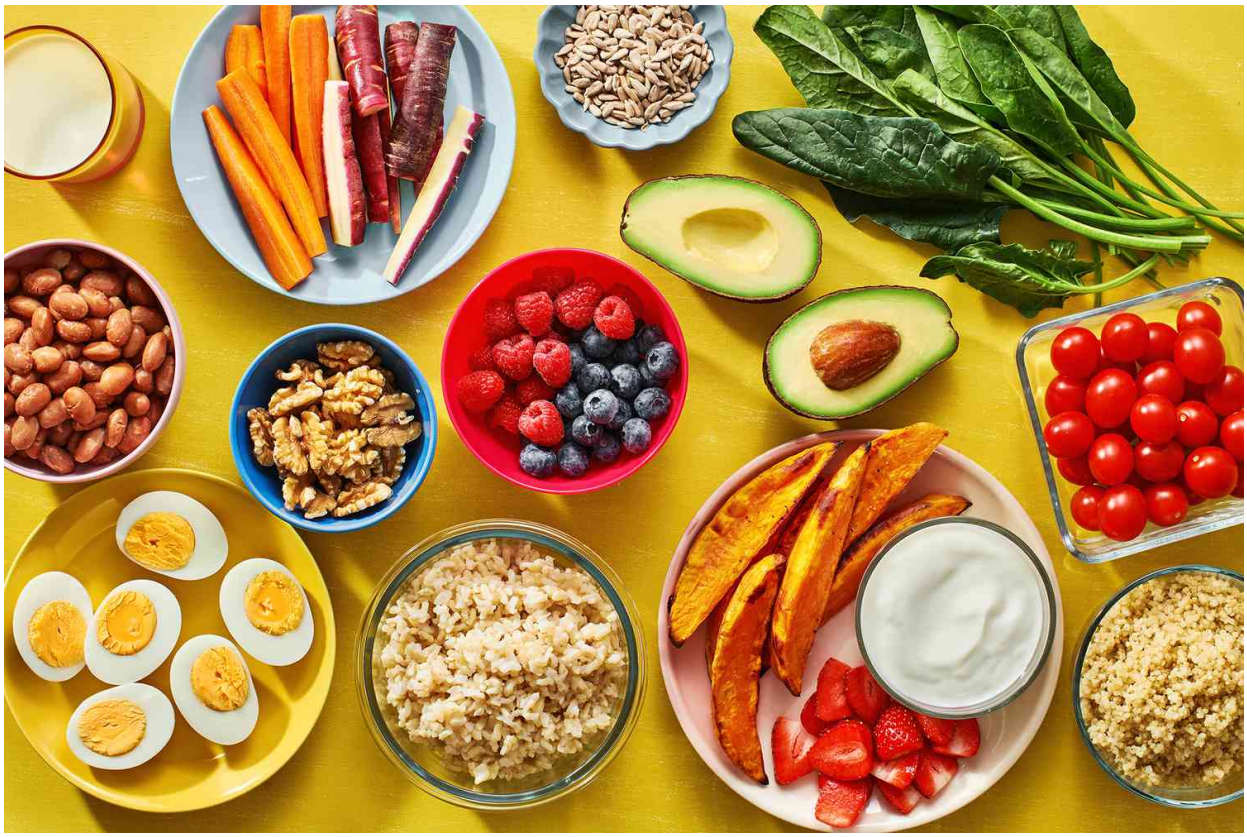

of 35 QID: 19954 Marks: 1

A need is something we must have to live. A want is something we would like to have. But we can live without it.
Choose whether 'Healthy Food' is a need or a want

- A. Want
- B. Need

Question: 12

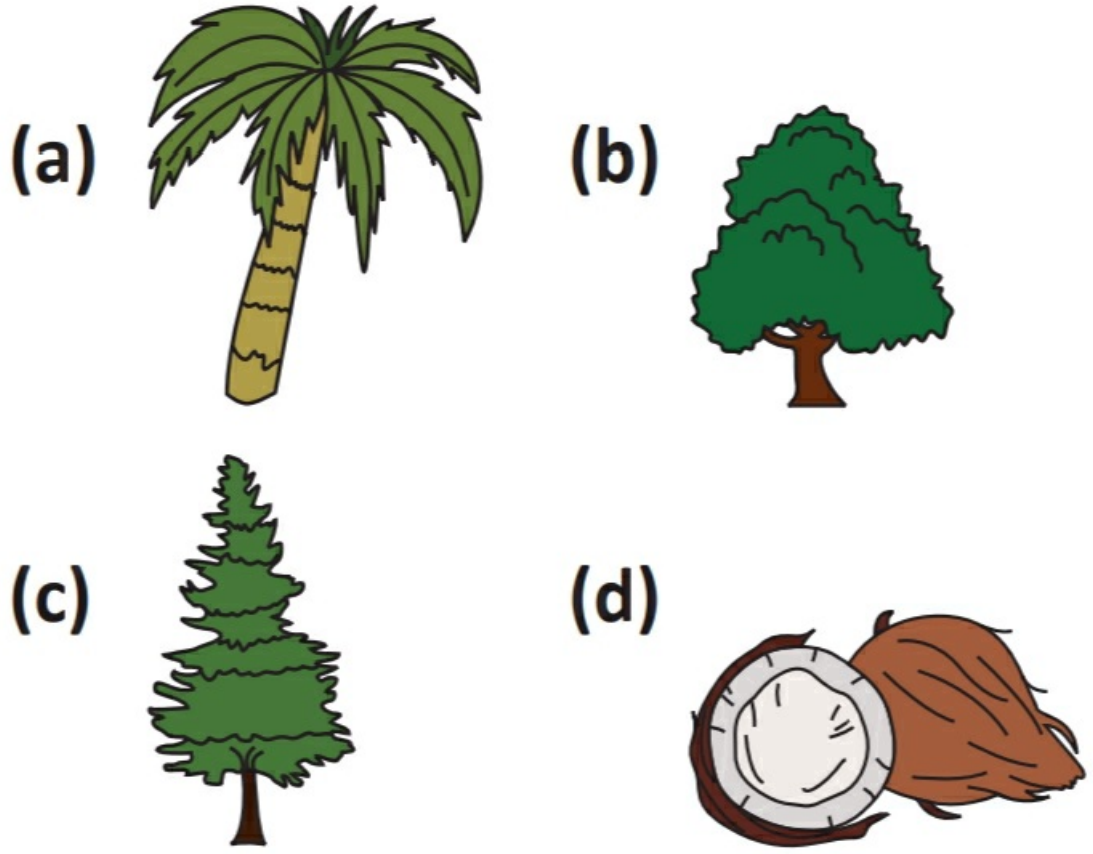

of 35 QID: 19955 Marks: 1

Choose the odd one out.

- A. a
- B. b
- C. c
- D. d

Question: 13 of 35 QID: 19956 Marks: 1

select the odd one out

- A. Peacock
- B. Owl
- C. Eagle
- D. Rabbit

Question: 14 of 35 QID: 19957 Marks: 1

select the odd one out

- A. tortoise
- B. mouse
- C. cat
- D. dog

Question: 15

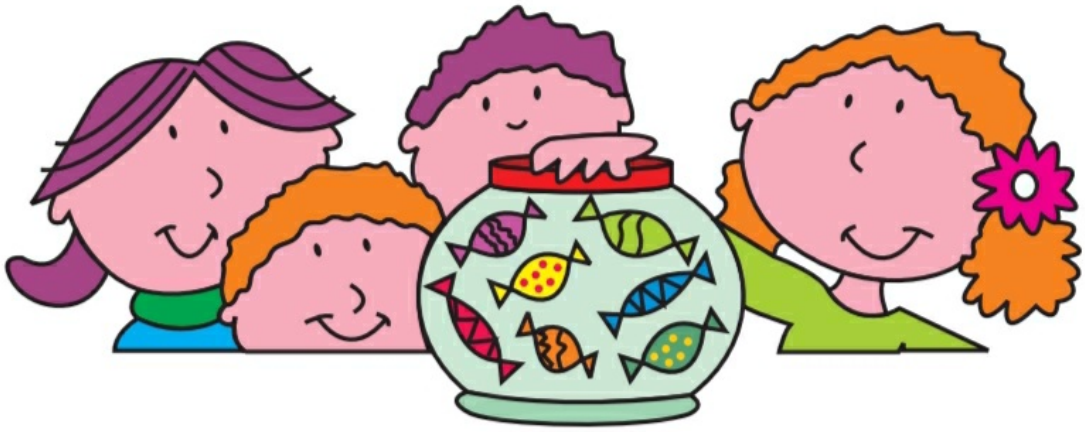

of 35 QID: 19958 Marks: 1

There are many candies _____ the jar.

- A. Beside
- B. inside
- C. under
- D. over

Question: 16

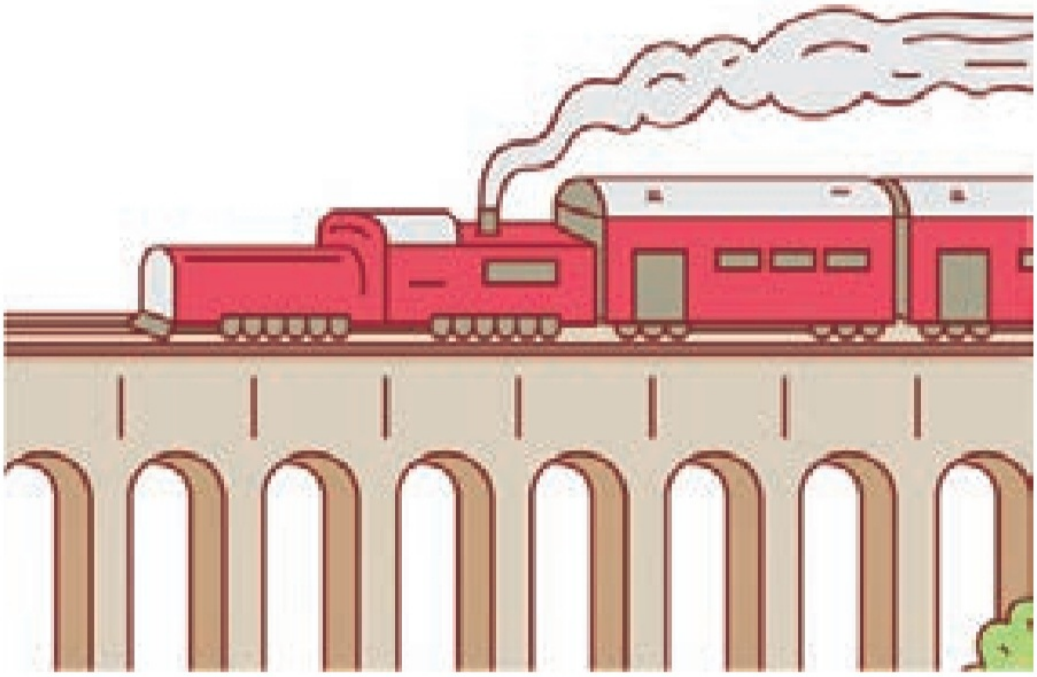

of 35 QID: 19959 Marks: 1

The train is moving _____ the track.

- A. On
- B. Under
- C. In
- D. Near

Question: 17

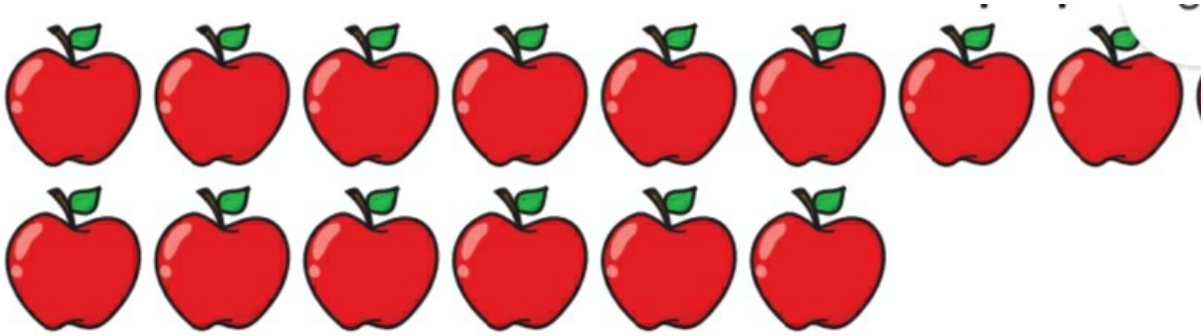

of 35 QID: 19960 Marks: 1

How many groups of 2's can be formed from these apples

- A. 7
- B. 5
- C. 3
- D. 9

Question: 18

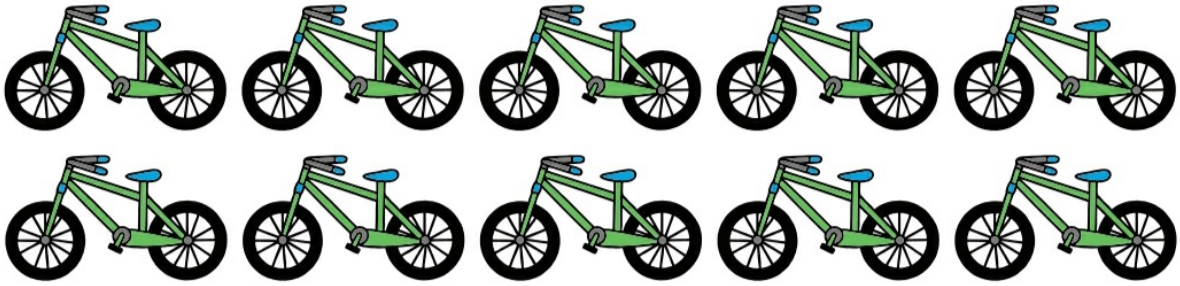

of 35 QID: 19961 Marks: 1

Five groups of_____ bicycles each can be formed from the given bicycles.

- A. 5
- B. 2
- C. 3
- D. 1

Question: 19

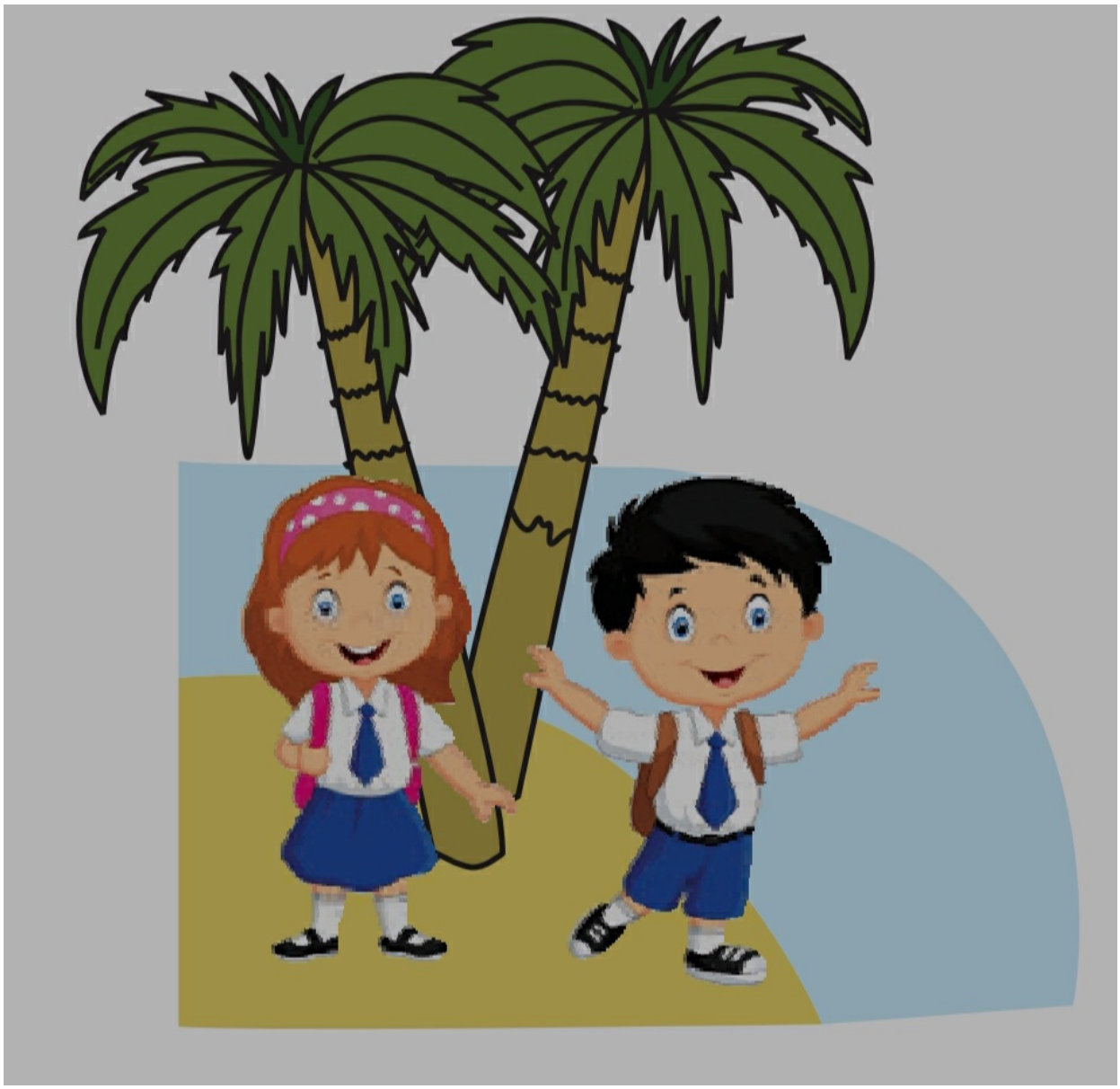

of 35 QID: 19962 Marks: 1

Observe the scene and answer the question:
Kids are standing _____ the beach.

- A. on
- B. near
- C. below
- D. in

Question: 20 of 35 QID: 19963 Marks: 1

Select the odd one out.

(a)

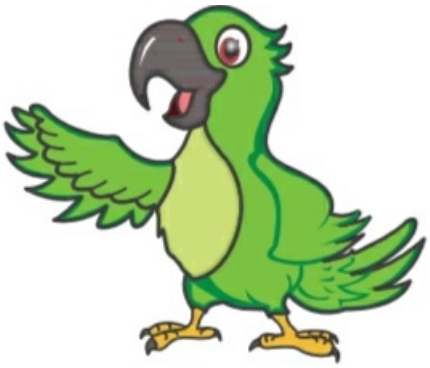

(b)

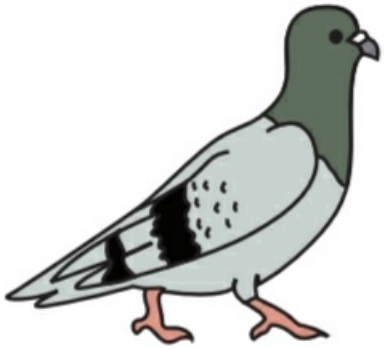

(c)

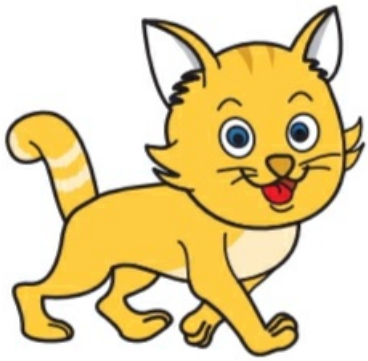

(d)

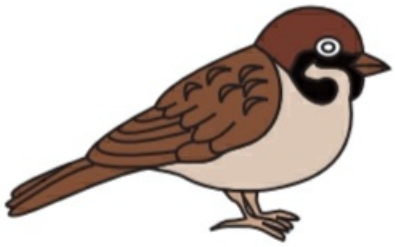

- **A.** a
- **B.** b
- **C.** c
- **D.** d

Question: 21

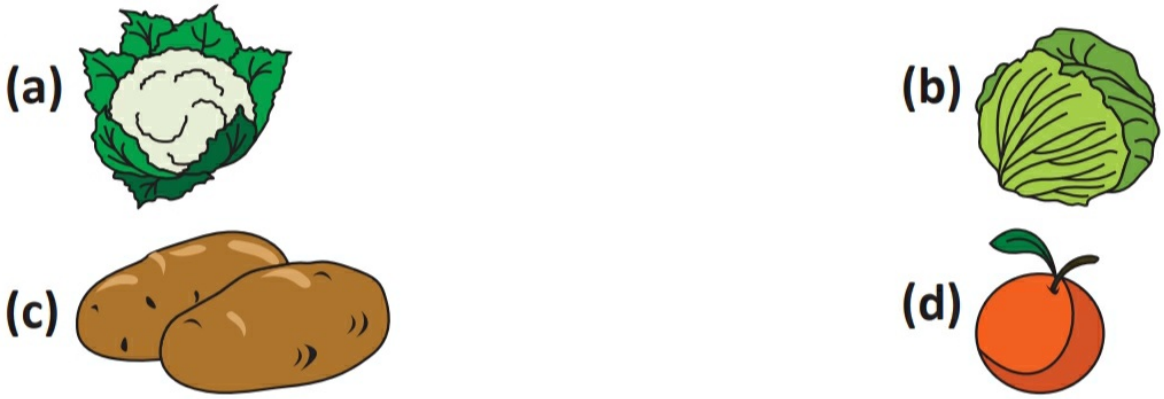

of 35 QID: 19964 Marks: 1

Find the odd one out.

- A. a
- B. b
- C. c
- D. d

Question: 22

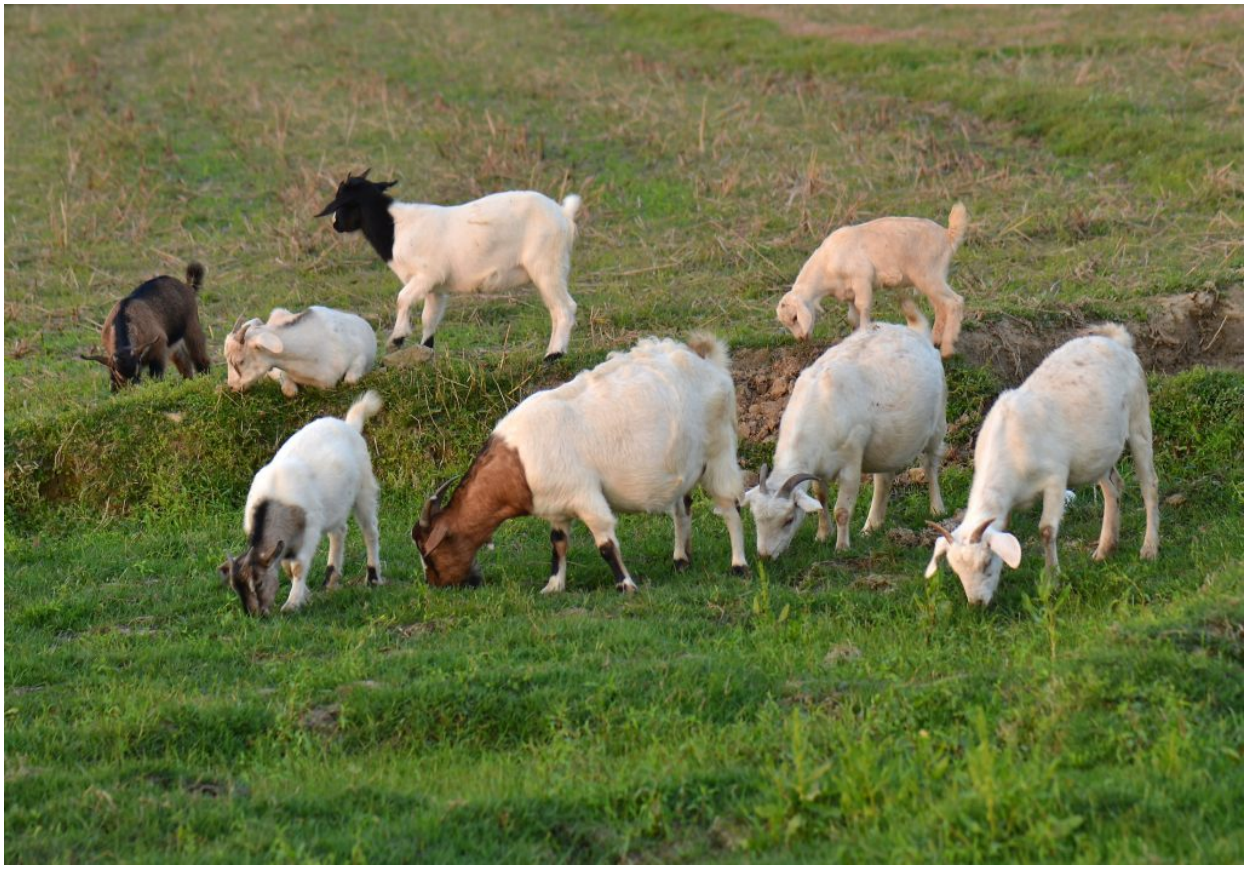

of 35 QID: 19965 Marks: 1

How many Goats are there?

- A. 8
- B. 9
- C. 7
- D. 3

Question: 23 of 35 QID: 19966 Marks: 1

What month comes right after July?

- A. February
- B. Augist
- C. June
- D. May

Question: 24 of 35 QID: 19967 Marks: 1

Which of these is arranged in the correct order of weight (from heavier to lighter)?

- A. Cricket Ball, Golf ball, Football
- B. Golf Ball, Cricket ball, Football
- C. Football, Golf ball, Cricket ball
- D. Football, Cricket ball, Golf ball

Question: 25

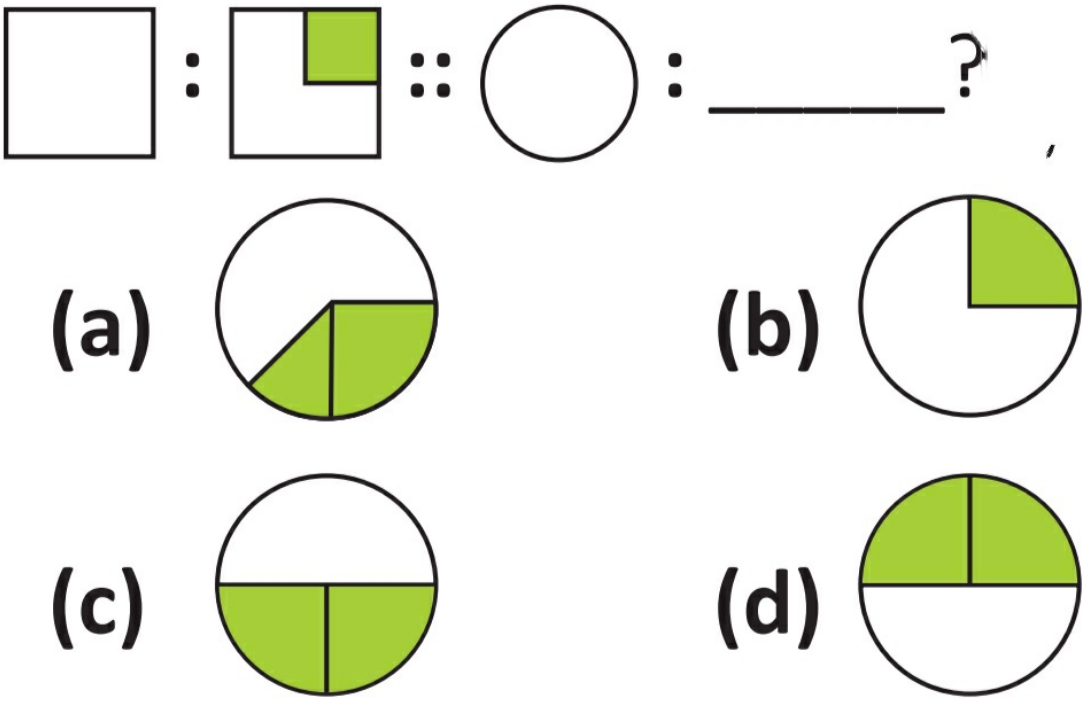

of 35 QID: 19968 Marks: 1

Identify the relationship of given pair and find the missing figure.

- A. a
- B. b
- C. c
- D. d

Question: 26

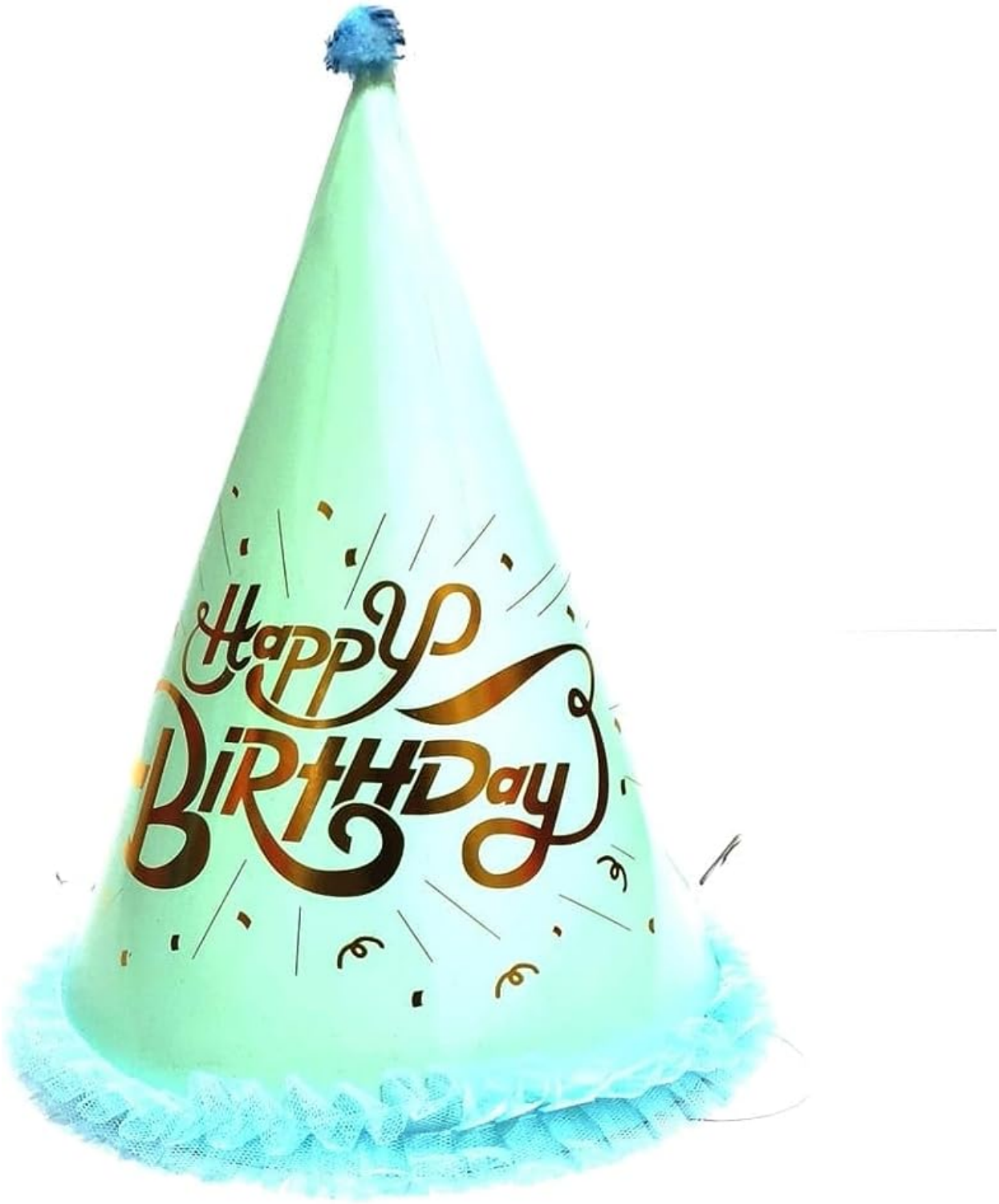

of 35 QID: 19969 Marks:1

If in some way rectangle is related to notebook, then in the same way what is related to Birthday Cap?

- A. Square
- B. Triangle
- C. Circle
- D. Rectangle

Question: 27

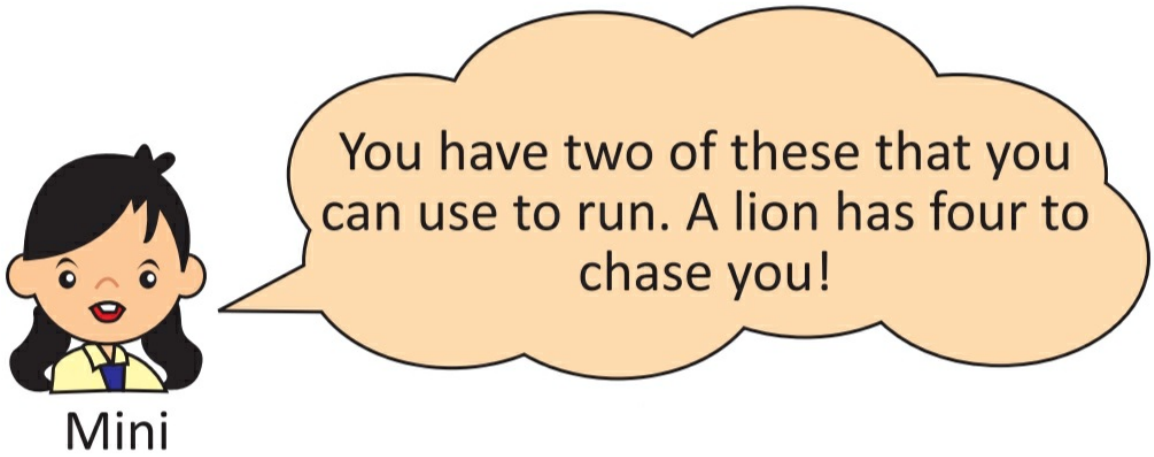

of 35 QID: 19970 Marks:1

Mini is talking about?

- A. ears
- B. legs
- C. hands
- D. eyes

Question: 28 of 35 QID: 19971 Marks:1

Read the story.

James loves to go to his family's cabin in the mountains. Yesterday, James explored the woods with his sister. Today, James and his dad took the boat out on the lake. Then, they all had dinner out on the porch. Tomorrow, James and his family will go mountain biking!

What happened yesterday?

- **A.** James and his dad took the boat out on the lake

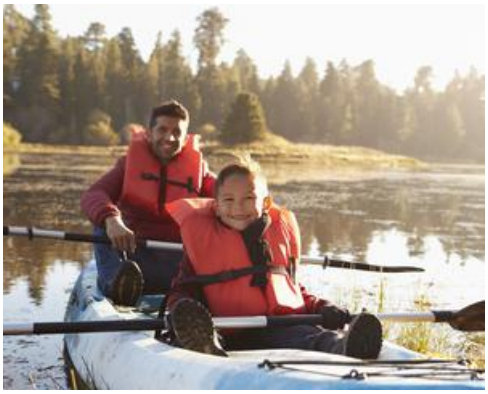

- **B.** James explored the woods with his sister

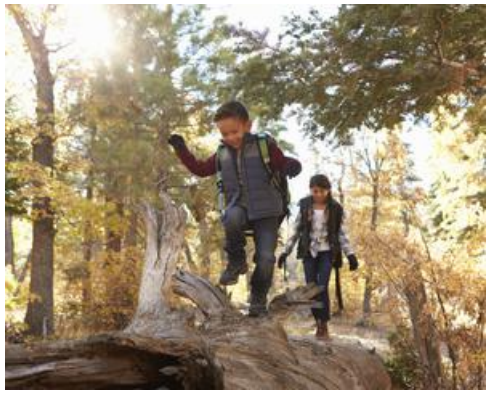

- **C.** James and his family had dinner on the porch

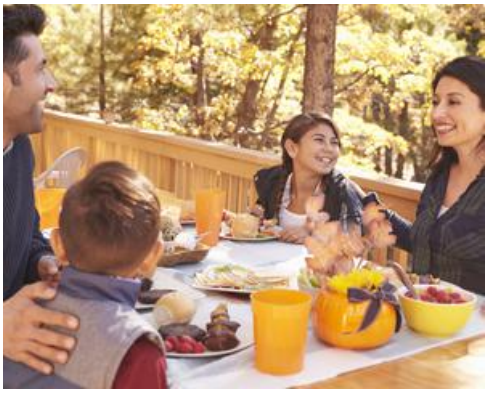

Question: 29

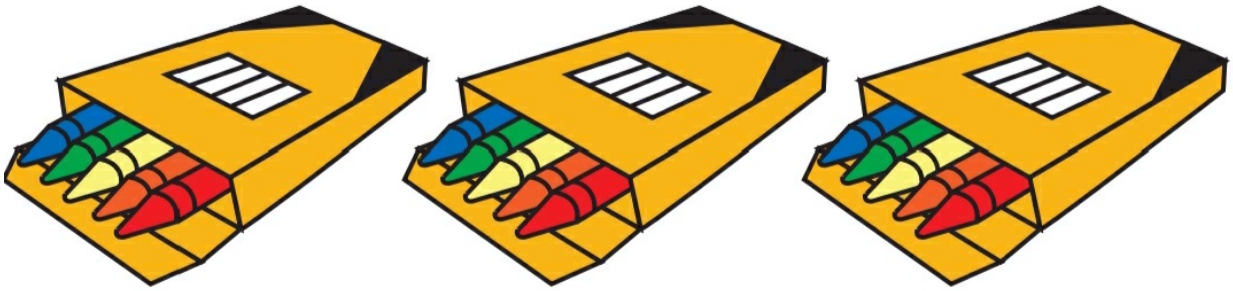

of 35 QID: 19972 Marks:1

There are 5 crayons in a box. How many crayons of red colour are there altogether?

- **A.** 5
- **B.** 1
- **C.** 6
- **D.** 8

Question: 30 of 35 QID: 19973 Marks:1

If dog is related to dog house in some way then in the same way what is related to pond?

- A. owl
- B. cat
- C. fish
- D. monkey

Question: 31 of 35 QID: 19974 Marks:1

There is a certain relationship between the pair;

Eiffel Tower:France :: Angkor Wat:

- A. Australia
- B. India
- C. China
- D. Cambodia

Question: 32 of 35 QID: 19975 Marks:1

There is a certain relationship between the pair; carrot :rabbit:: parrot:?

- A. Chilli
- B. Bone
- C. Banana
- D. Milk

Question: 33 of 35 QID: 19976 Marks:1

When you want to learn something, you can find a book about it. You can look at the cover and title to help you read the right book.
If you want to learn about how people travel on rivers. Which book should you read?

A.

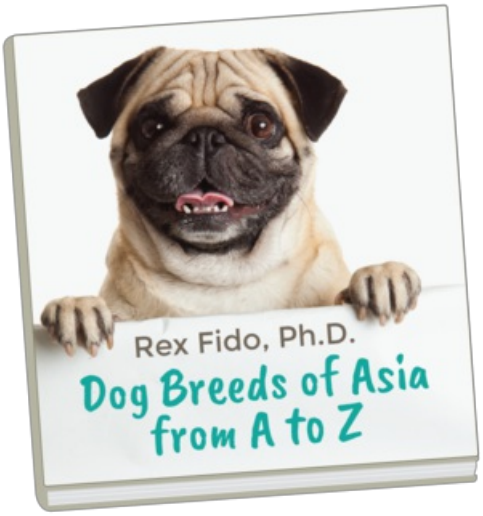

B.

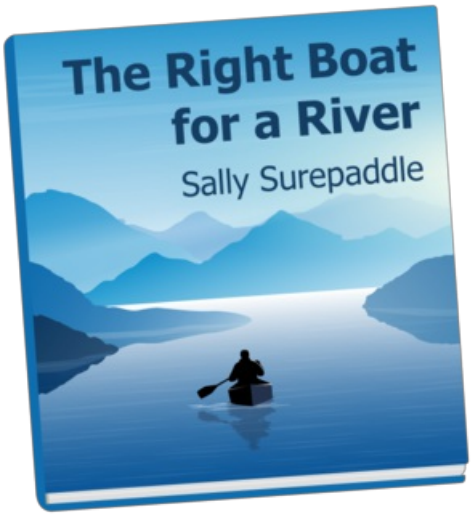

Question: 34 of 35 QID: 19977 Marks:1

I am a doctor. I help you get better when you are sick or hurt. What tools do I use?

A. 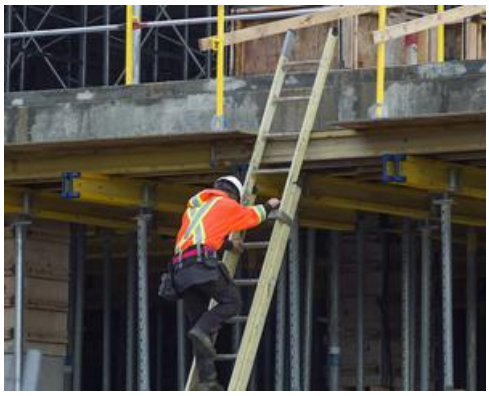

B. 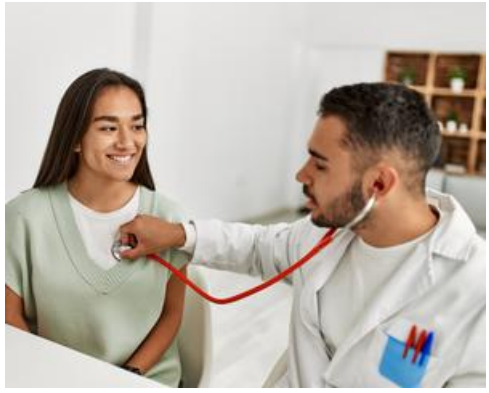

C. 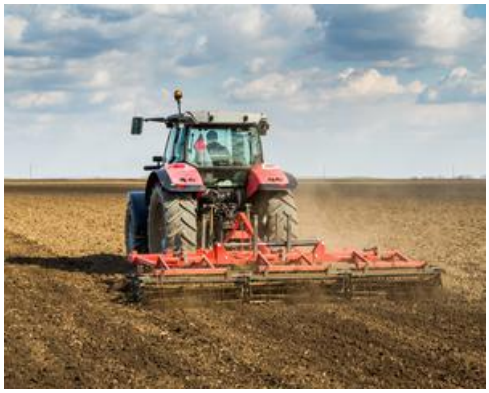

D. 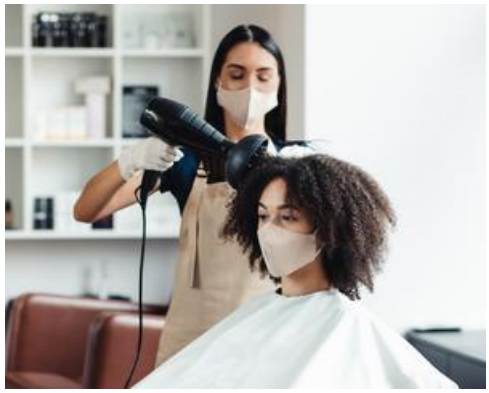

Question: 35

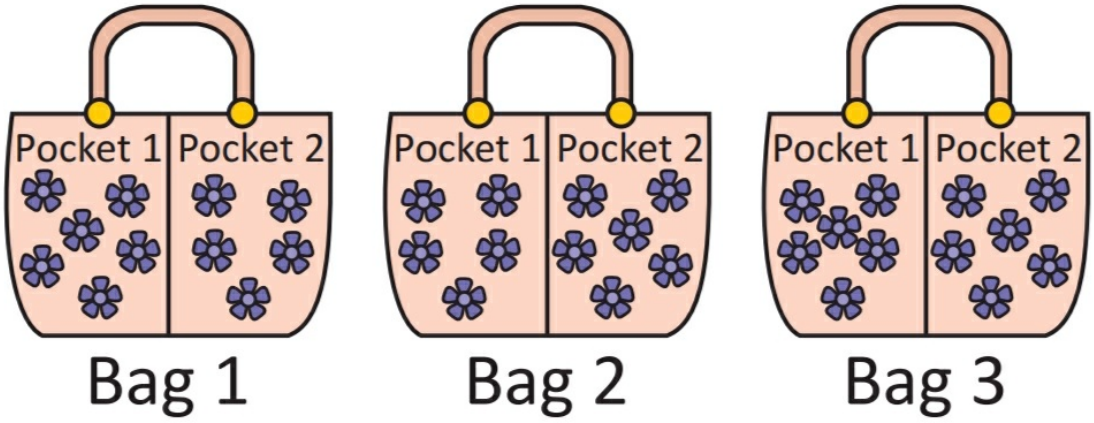

of 35 QID: 19978 Marks:1

Which bag contains maximum number of flowers?

A. 1

B. 3

C. 2

D. Both a and b

--- END OF QUESTION PAPER ---